Name: _____

Skip Counting by 2's

2	4	6	8	10
12	14	16	18	20
22	24	26	28	30
32	34	36	38	40
42	44	46	48	50

Name: _____

Skip Counting by 2's

52	54	56	58	60
62	64	66	68	70
72	74	76	78	80
82	84	86	88	90
92	94	96	98	100

Name: _____

Skip Counting by 2's

Count by 2's and write the missing numbers.

2	4		8	10
12		16		20
22		26	28	
32		36	38	40
42		46		50

Name: _____

Skip Counting by 2's

Count by 2's and write the missing numbers.

52		56	58	60
62		66		70
			78	80
	84		88	
	94	96		

kidsactivityzone.com

Name: _____

Skip Counting by 5's

5	10	15	20	25
30	35	40	45	50
55	60	65	70	75
80	85	90	95	100

Name: _____

Skip Counting by 5's

Count by 5's and write the missing numbers.

5	10			25
30			45	
		65		75
80		90		100

Name: _____

Skip Counting by 10's

10 20 30

40 50 60

70 80 90

100

kidsactivityzone.com

Name: _____

Skip Counting by 10's

Count by 10's and write the missing numbers.

	20	30
40		
		90
	100	

kidsactivityzone.com